JUMP Math

Writing Numbers Challenge

Level A

jump math™

MULTIPLYING POTENTIAL.

Copyright © 2013 JUMP Math

Excerpts from this publication may be reproduced under licence from Access Copyright, or with the express written permission of JUMP Math, or as permitted by law.

All rights are otherwise reserved, and no part of this publication may be reproduced, stored in a retrieval system, or transmitted in any form or by any means, electronic, mechanical, photocopying, scanning, recording or otherwise, except as specifically authorized.

JUMP Math
One Yonge Street, Suite 1014
Toronto, Ontario M5E 1E5
Canada
www.jumpmath.org

Writer: Dr. John Mighton
Layout: Linh Lam, Gabriella Kerr
Cover Layout: Gabriella Kerr
Cover Photograph: © iStockphoto.com/defun

ISBN 978-1-927457-27-6

Printed and bound in Canada

W-1A: Drawing Lines without a Ruler

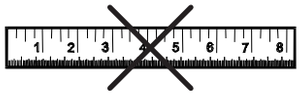

Draw a straight line to join the dots. Example:

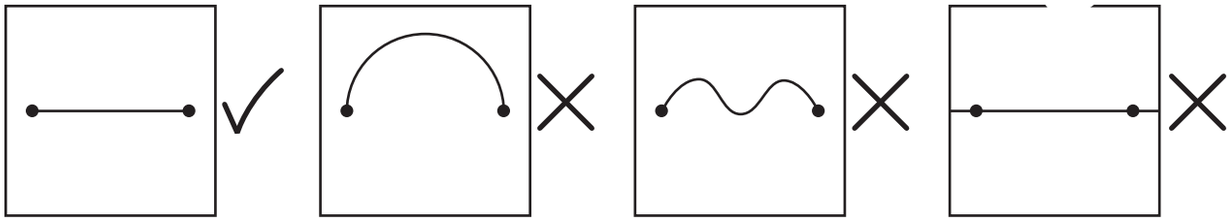

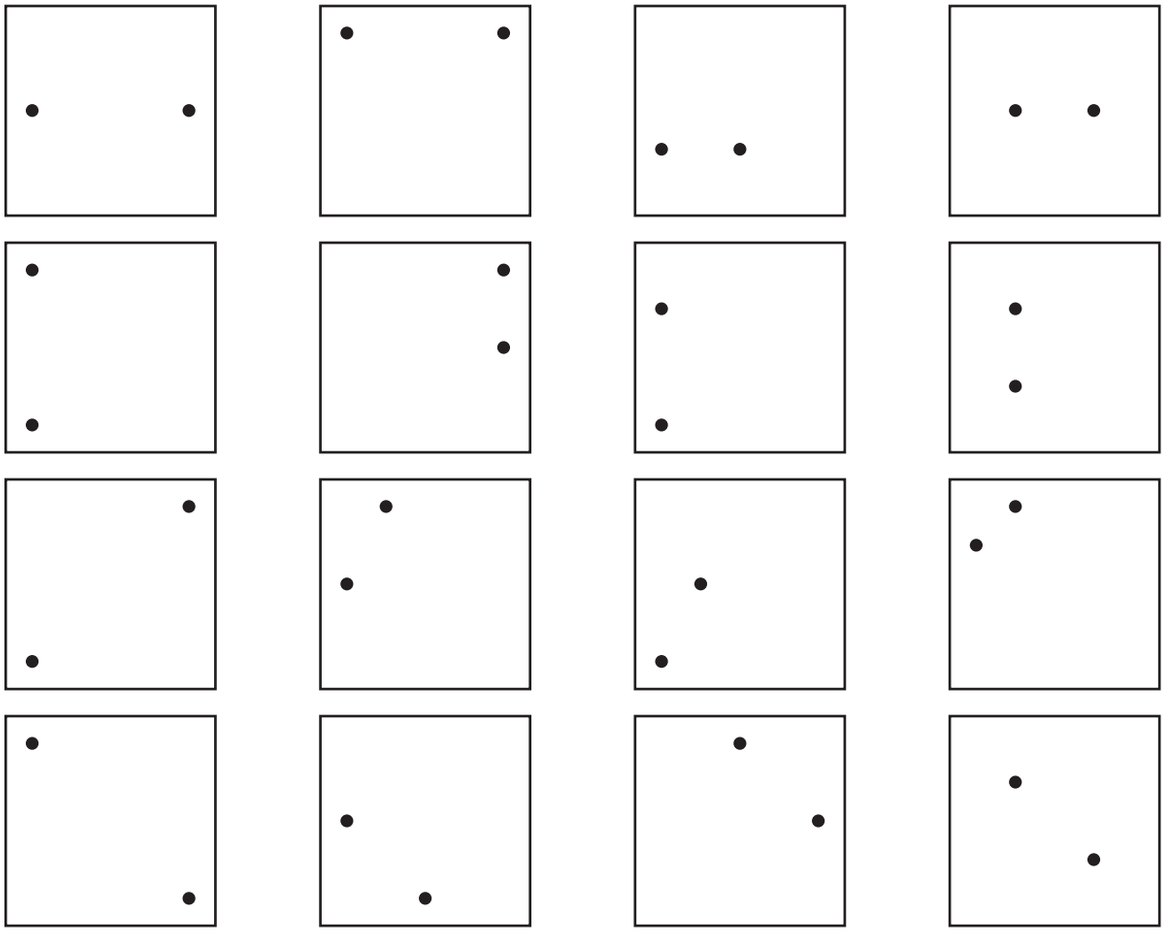

Now join all the dots.

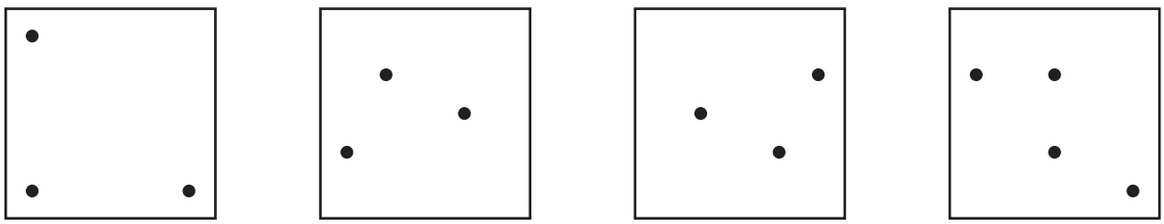

COPYRIGHT © 2013 JUMP MATH: NOT TO BE COPIED.

A_WritingNumbersChallenge_Student_R1b.indd 1 8/30/17 2:12:19 PM

W-1B

Join the dots in order.

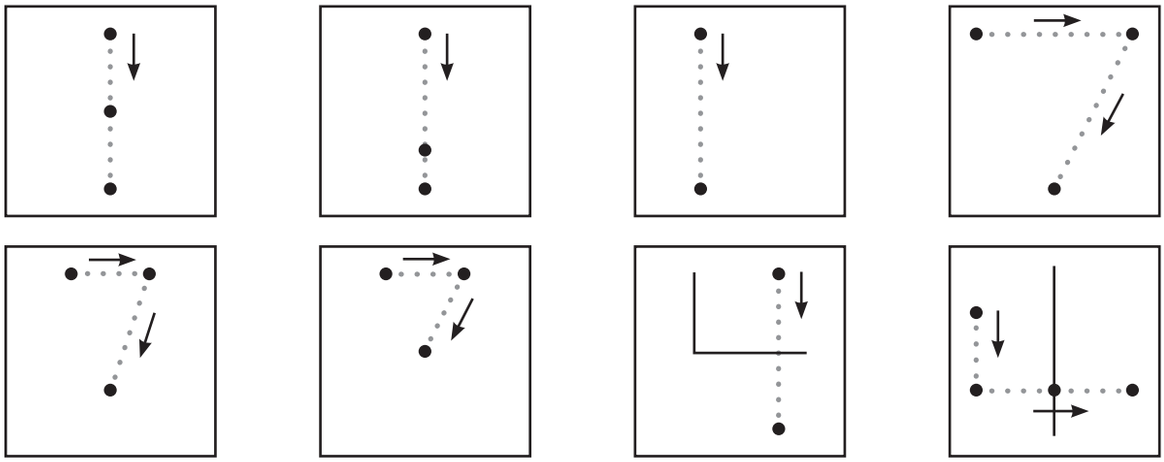

Trace.

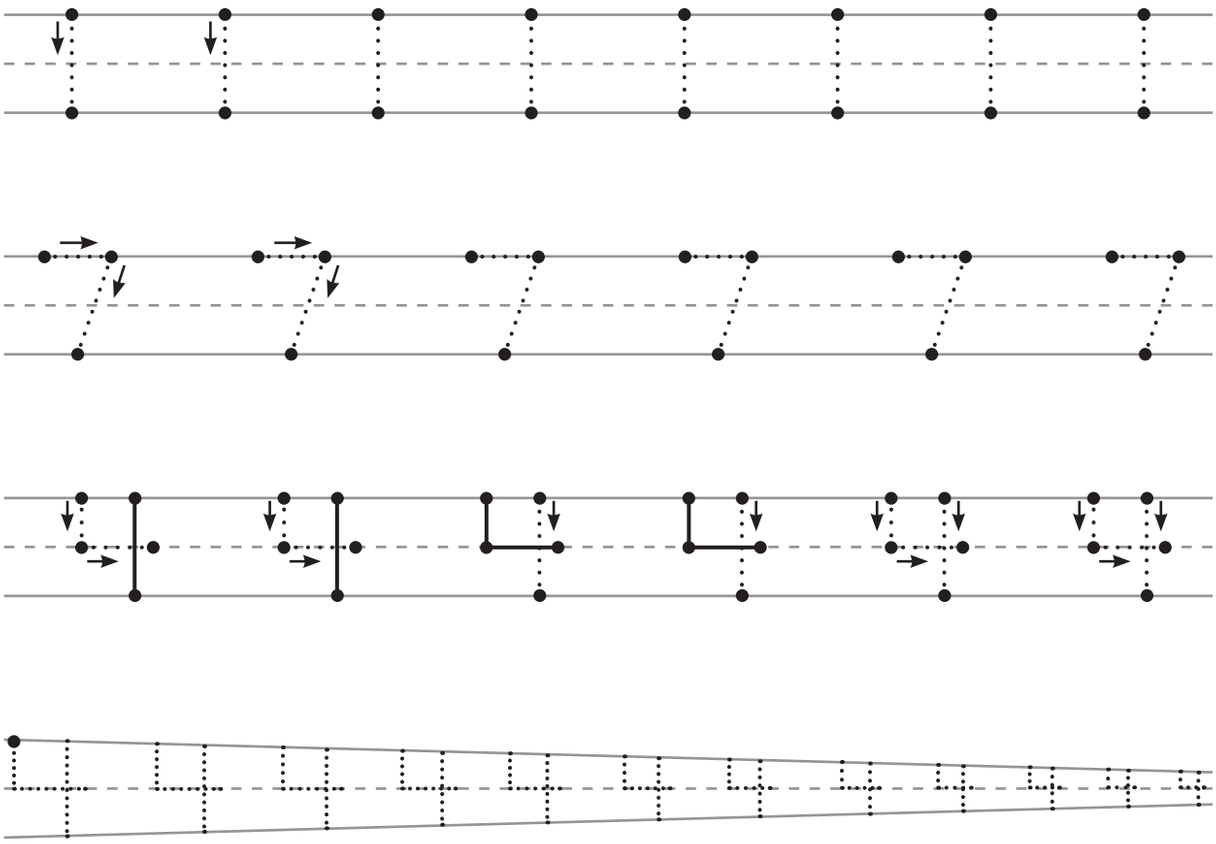

COPYRIGHT © 2013 JUMP MATH: NOT TO BE COPIED.

A_WritingNumbersChallenge_Student_R1b.indd 2 8/30/17 2:12:19 PM

W-2A: Writing Numbers

Trace.

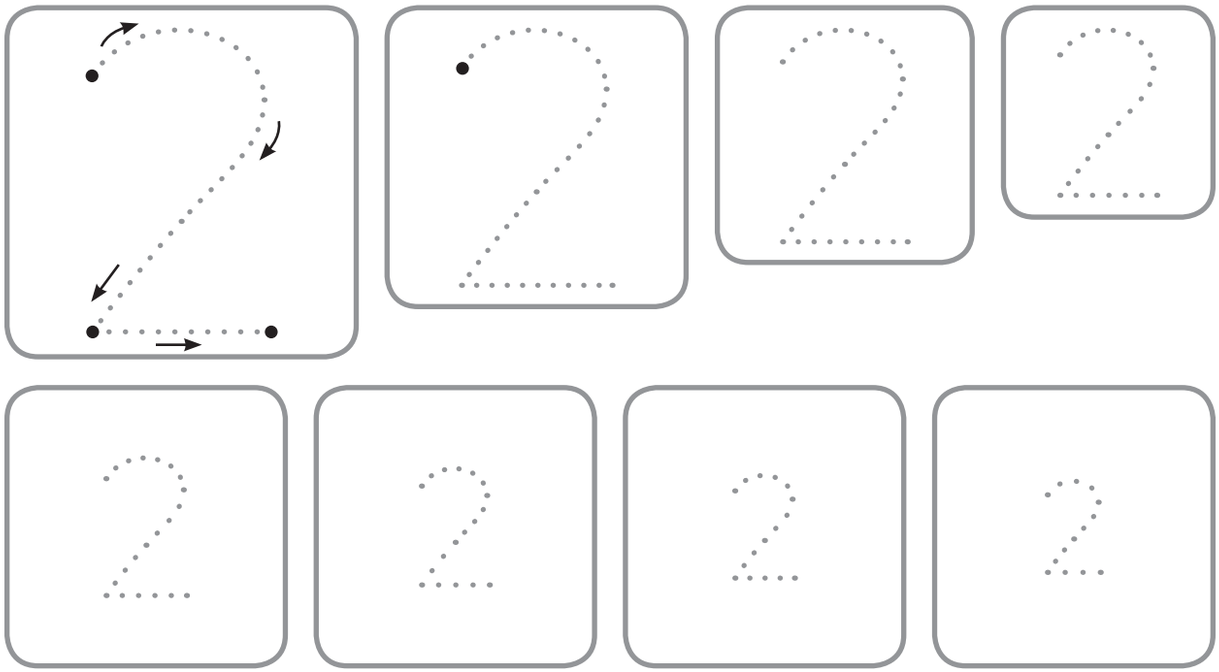

Trace.

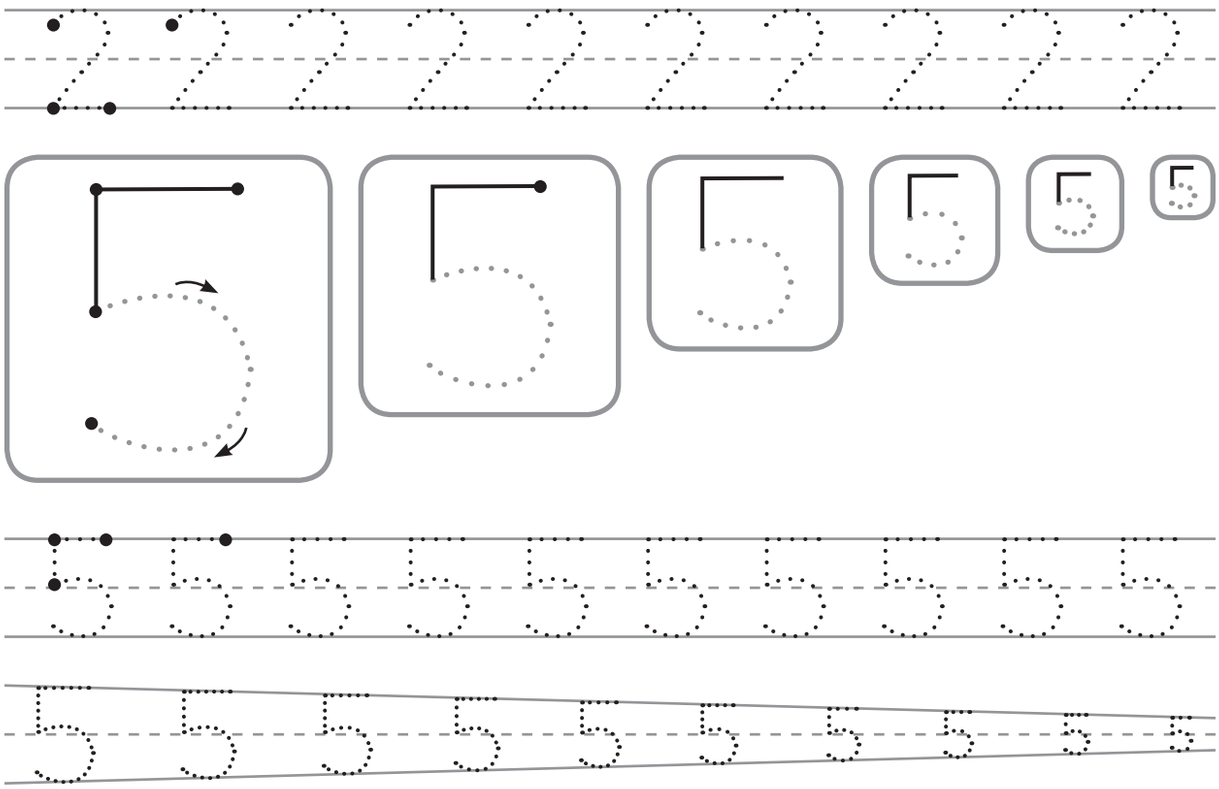

COPYRIGHT © 2013 JUMP MATH: NOT TO BE COPIED.

A_WritingNumbersChallenge_Student_R1b.indd 3 8/30/17 2:12:20 PM

W-2B

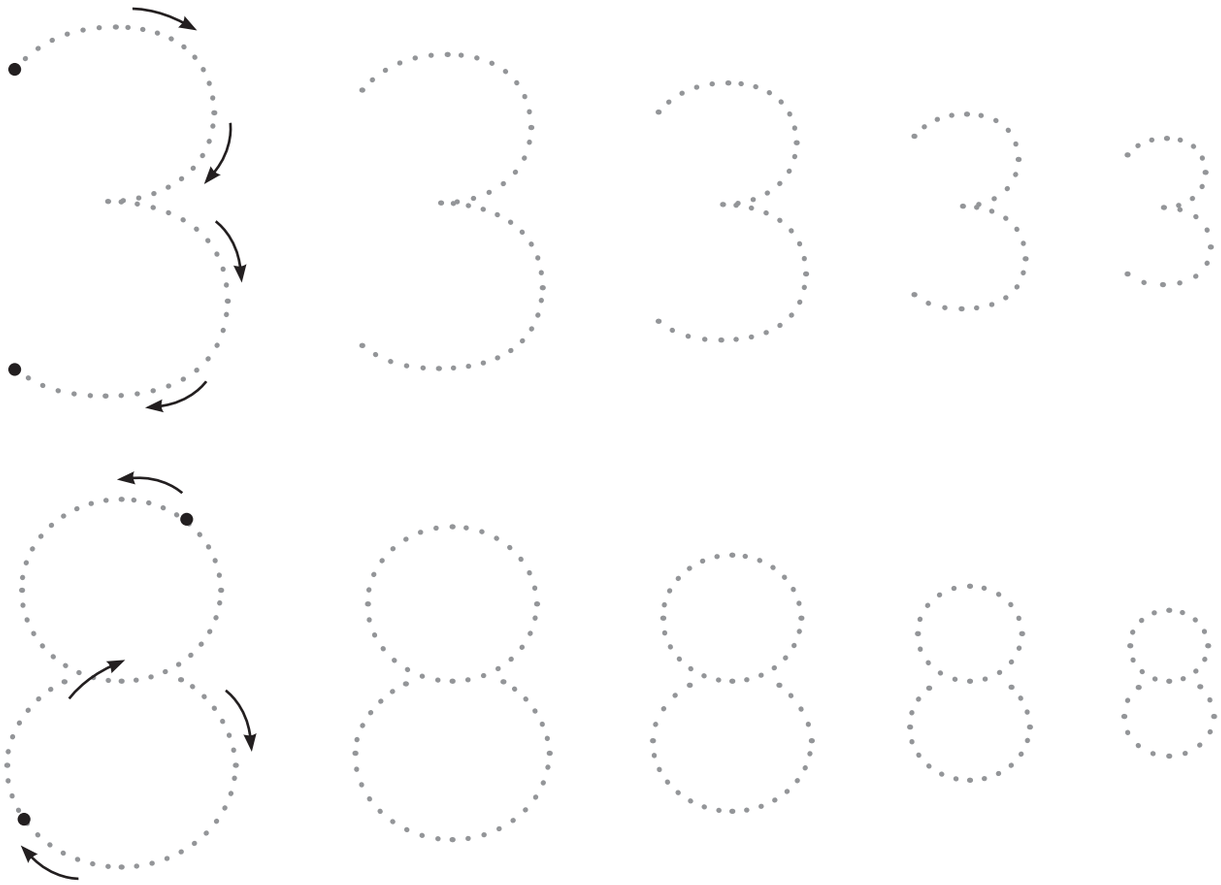

Trace.

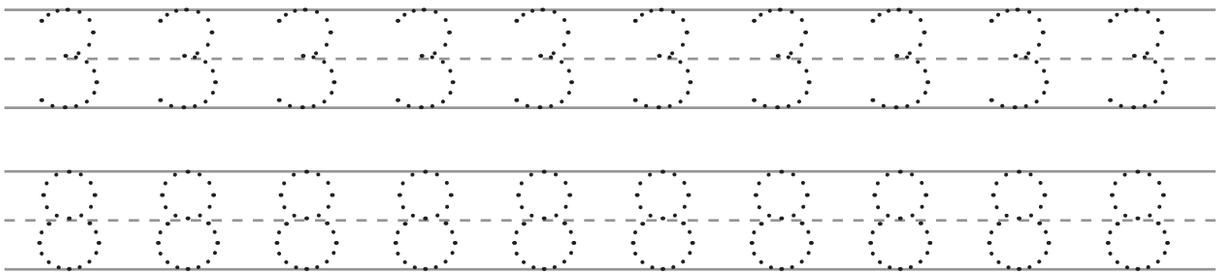

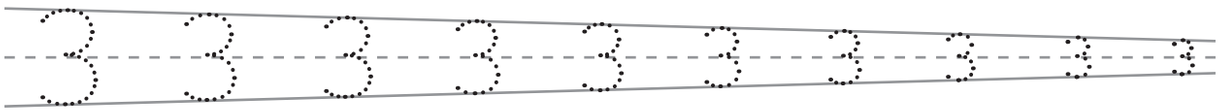

How small can you make a 3?

COPYRIGHT © 2013 JUMP MATH: NOT TO BE COPIED.

A_WritingNumbersChallenge_Student_R1b.indd 4 8/30/17 2:12:22 PM

W-2B

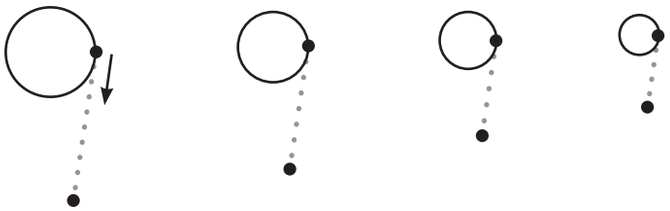

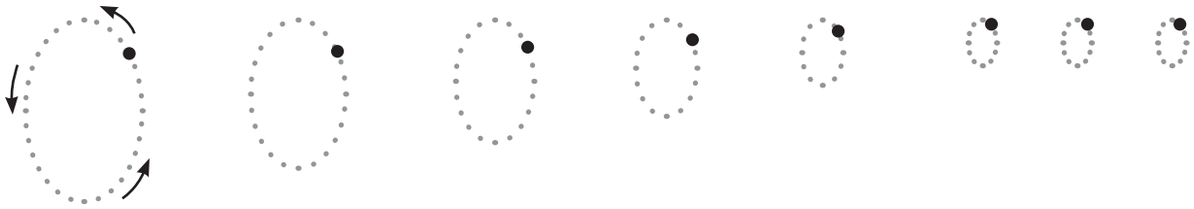

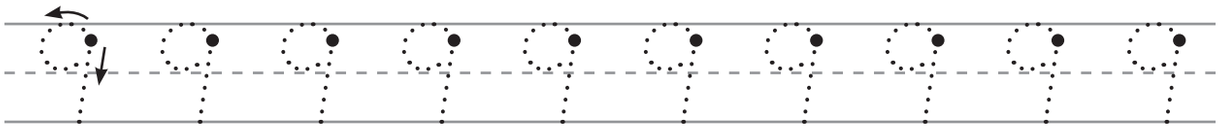

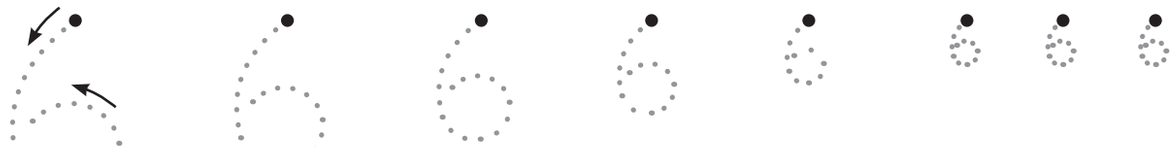

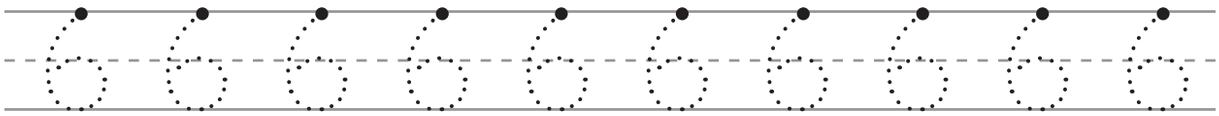

Trace.

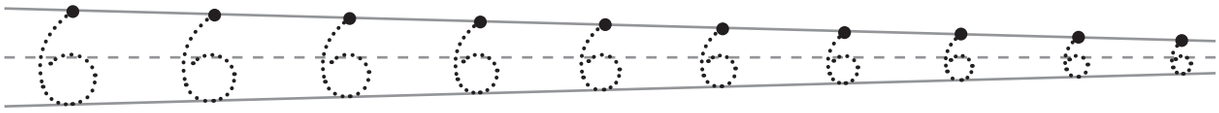

How small can you make a 6?

COPYRIGHT © 2013 JUMP MATH: NOT TO BE COPIED.

A_WritingNumbersChallenge_Student_R1b.indd 5 8/30/17 2:12:23 PM

W-2C

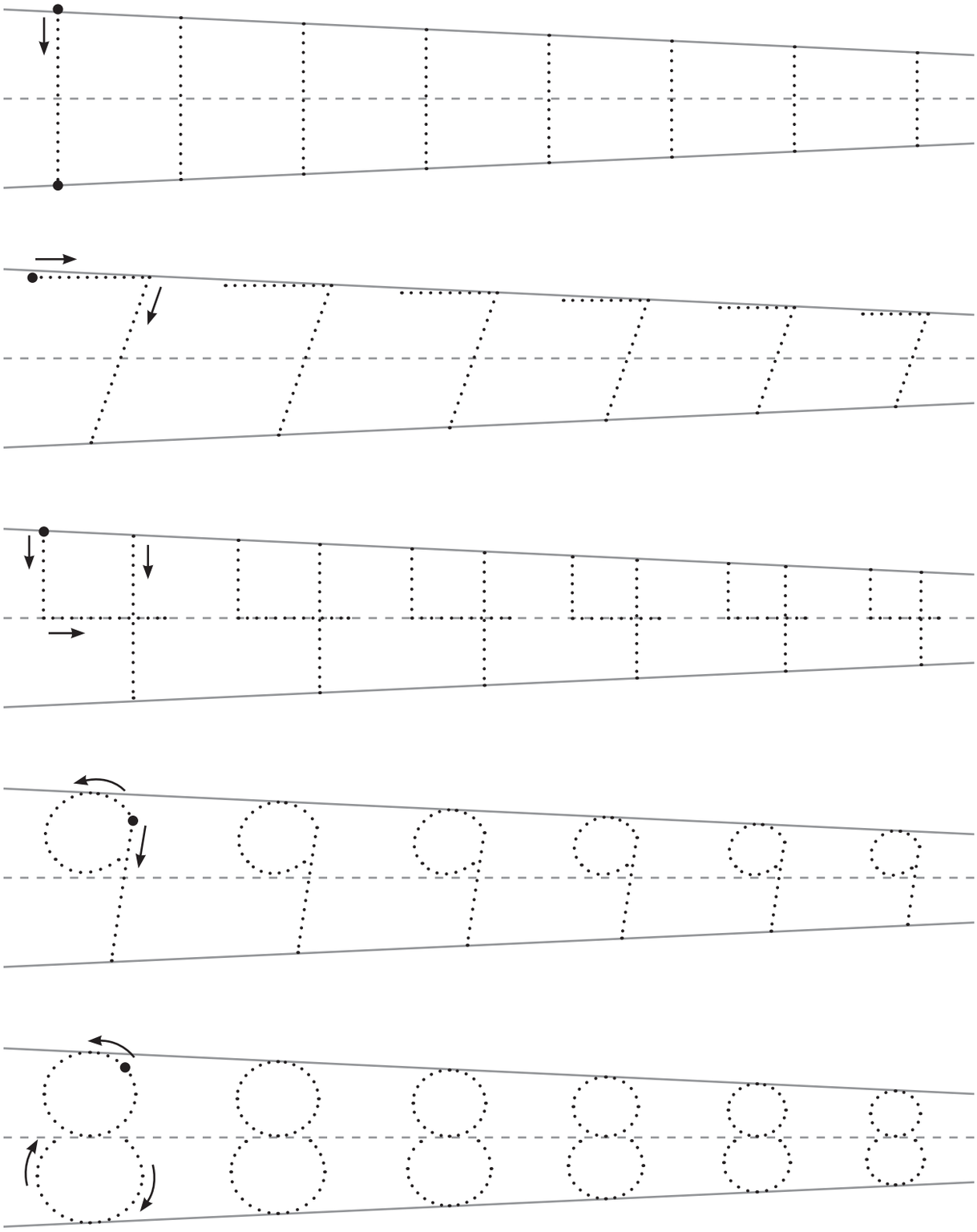

Trace the numbers.

COPYRIGHT © 2013 JUMP MATH: NOT TO BE COPIED.

A_WritingNumbersChallenge_Student_R1b.indd 6 8/30/17 2:12:23 PM

W-2C

3 3 3 3 3 3

6 6 6 6 6 6

2 2 2 2 2 2

5 5 5 5 5 5

Draw 2 as many times as you can fit.

2

COPYRIGHT © 2013 JUMP MATH: NOT TO BE COPIED.

A_WritingNumbersChallenge_Student_R1b.indd 7 8/30/17 2:12:25 PM

W-2C

How small can you trace the numbers?

2 2 2 2 2 2 2 2 2 2

3 3 3 3 3 3 3 3 3 3

8 8 8 8 8 8 8 8 8 8

9 8 7 6 5 4 3 2 1

Trace the addition.

1 + 1 = 2 3 + 1 = 4

2 + 2 = 4 1 + 2 = 3

COPYRIGHT © 2013 JUMP MATH: NOT TO BE COPIED.

A_WritingNumbersChallenge_Student_R1b.indd 8 8/30/17 2:12:27 PM

W-3A: Writing the Missing Number

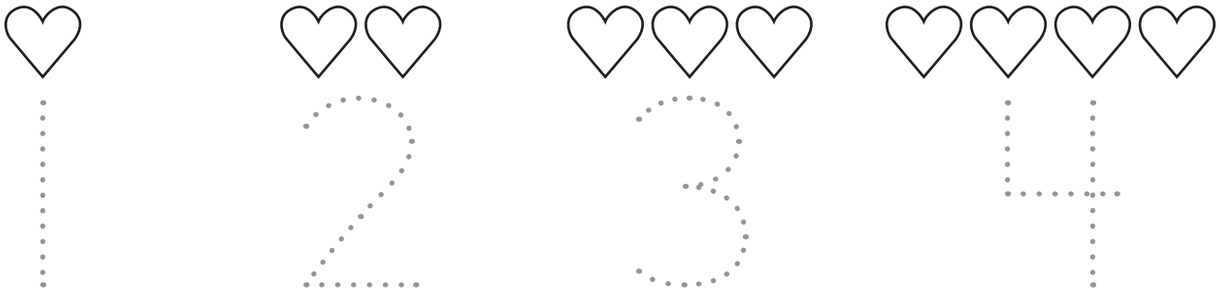

Trace the numbers.

Write the missing number.

1, 2, ☐, 4

1, ☐, 3, 4

1, 2, 3, ☐

☐, 2, 3, 4

Write the missing numbers.

☐, 2, 3, ☐

1, ☐, 3, ☐

COPYRIGHT © 2013 JUMP MATH: NOT TO BE COPIED.

A_WritingNumbersChallenge_Student_R1b.indd 9 8/30/17 2:12:28 PM

W-3B

Trace the numbers in order.

1 2 3 4 5 6 7 8 9 10

Write the missing number.

1, 2, 3, 4, ☐, 6, 7, 8, 9, 10

2, 3, ☐, 5

6, 7, 8, ☐

Write the missing numbers.

1, ☐, ☐, 4

5, ☐, 7, ☐

☐, 2, ☐, 4, ☐, 6, ☐, 8

1, 2, ☐, ☐, 5, ☐, ☐, 8

BONUS: (HINT: The first number isn't 1!)

☐, ☐, 4, ☐, 6, 7, ☐, 9

COPYRIGHT © 2013 JUMP MATH: NOT TO BE COPIED.

A_WritingNumbersChallenge_Student_R1b.indd 10 8/30/17 2:12:30 PM

W-3C

How many dots?

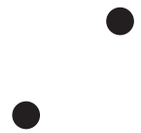

_____

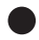

_____

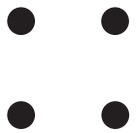

_____

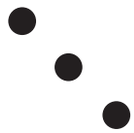

_____

How many stars?

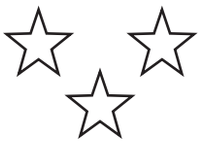

_____

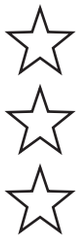

_____

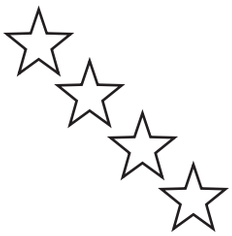

_____

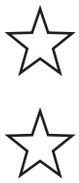

_____

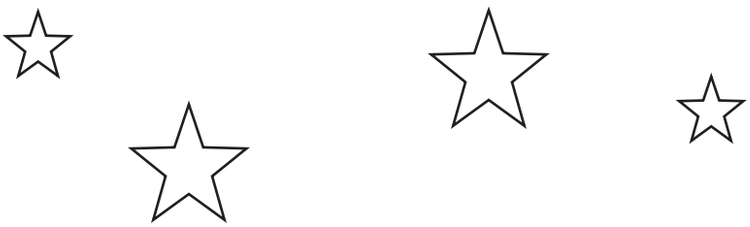

_____

COPYRIGHT © 2013 JUMP MATH: NOT TO BE COPIED.

A_WritingNumbersChallenge_Student_R1b.indd 11 8/30/17 2:12:31 PM

W-4A: Writing the Next Number

Trace the next number.

1 2 3

2 3 4

5 6 7

7 8 9

Trace the next 2 numbers.

1 2 3 4 5 6

3 4 5 6 7 8

COPYRIGHT © 2013 JUMP MATH: NOT TO BE COPIED.

A_WritingNumbersChallenge_Student_R1b.indd 12 8/30/17 2:12:32 PM

W-4A

Trace the next 2 numbers.

1 2 3 4 5 6 7 8

stop here

1 2 3 4 5 6 7 8

where to stop?

1 2 3 4 5 6 7 8

1 2 3 4 5 6 7 8

1 2 3 4 5 6 7 8

COPYRIGHT © 2013 JUMP MATH: NOT TO BE COPIED.

A_WritingNumbersChallenge_Student_R1b.indd 13 8/30/17 2:12:33 PM

W-4A

Trace the next 3 numbers.

1 2 3 4 5 6 7

4 5 6 7 8 9 10

2 3 4 5 6 7 8

3 4 5 6 7 8 9

COPYRIGHT © 2013 JUMP MATH: NOT TO BE COPIED.

A_WritingNumbersChallenge_Student_R1b.indd 14 8/30/17 2:12:35 PM

W-4B

☐ Trace the next 2 numbers.

☐ Add.

1 2 3 4 5 6 7 8 9

stop here

5 + 2 = 7

1 2 3 4 5 6 7 8 9

3 + 2 = _____

1 2 3 4 5 6 7 8 9

6 + 2 = _____

COPYRIGHT © 2013 JUMP MATH: NOT TO BE COPIED.

A_WritingNumbersChallenge_Student_R1b.indd 15 8/30/17 2:12:35 PM

W-4C

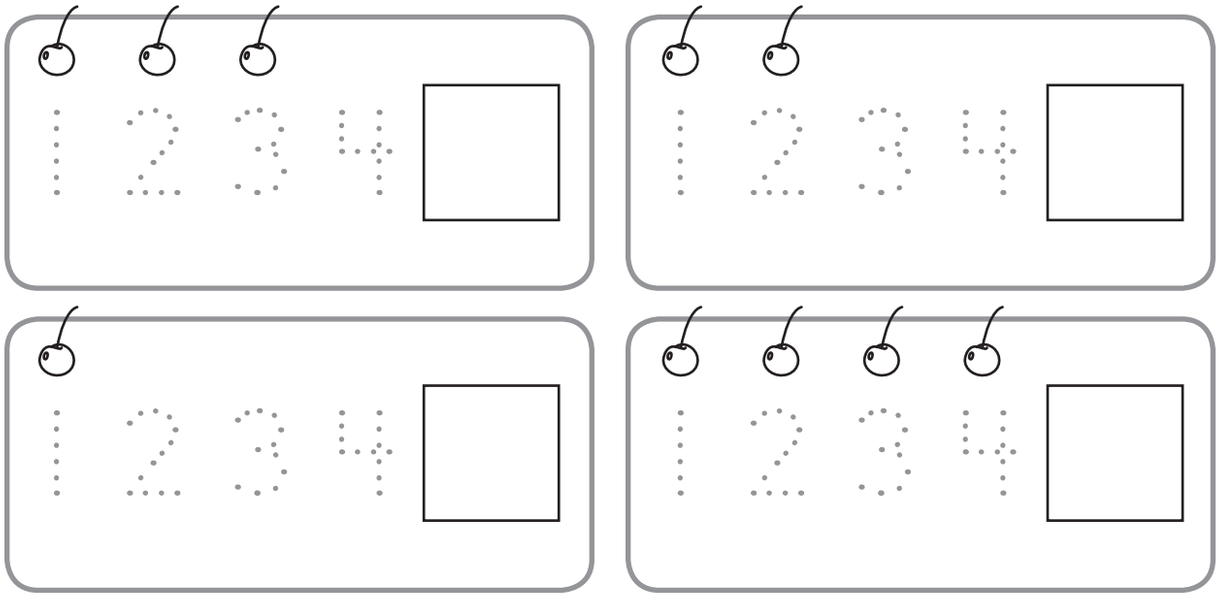

☐ Trace the numbers in order.

☐ Then write the number of cherries.

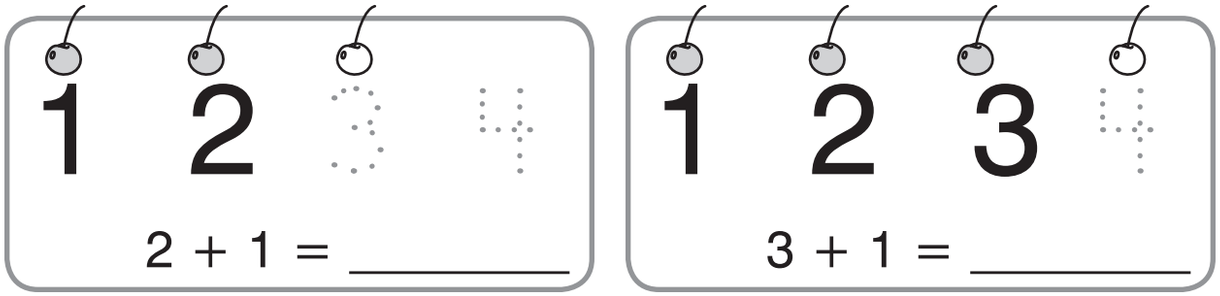

☐ Trace the next number.

☐ Add.

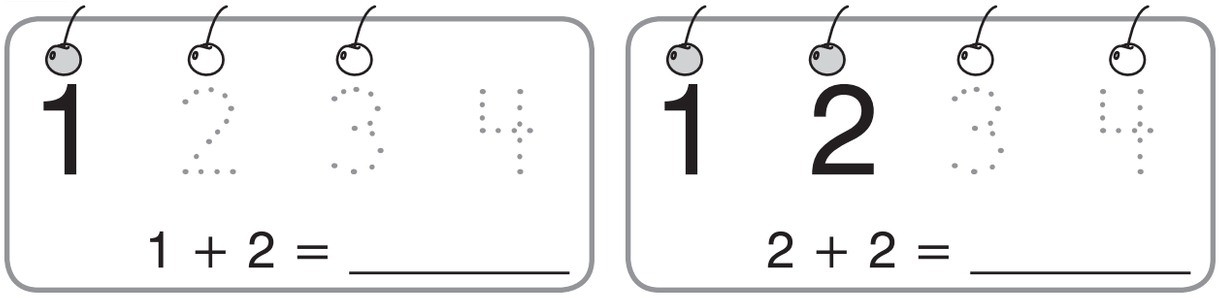

☐ Trace the next 2 numbers.

☐ Add.

COPYRIGHT © 2013 JUMP MATH: NOT TO BE COPIED.

A_WritingNumbersChallenge_Student_R1b.indd 16 8/30/17 2:12:37 PM

W-4C

Trace and add.

1 2 3 4

1 + 1 = _____

1 2 3 4

1 + 3 = _____

1 2 3 4

2 + 2 = _____

1 2 3 4

2 + 1 = _____

1 2 3 4

1 + 2 = _____

1 2 3 4

3 + 1 = _____

COPYRIGHT © 2013 JUMP MATH: NOT TO BE COPIED.

A_WritingNumbersChallenge_Student_R1b.indd 17 8/30/17 2:12:38 PM